Worksheet 1

A. Write the numbers in ascending order.

1. 99 72 81 52 _____ _____ _____ _____

2. 46 29 67 53 _____ _____ _____ _____

B. Write the numbers in descending order.

1. 59 98 81 41 _____ _____ _____ _____

2. 79 90 36 23 _____ _____ _____ _____

C. Add the following.

1.

	T	O
	3	4
+	1	5

_____

2.

	T	O
	1	4
+	6	3

_____

3.

	T	O
	2	5
+	2	1

_____

D. Subtract the following.

1.

	T	O
	3	9
–	2	4

_____

2.

	T	O
	5	8
–	2	4

_____

3.

	T	O
	9	7
–	6	6

_____

Teacher's Signature: _____ Remarks: _____

Worksheet 2

A. Multiply the following.

1. 7 × 5 = _____
2. 2 × 8 = _____
3. 3 × 9 = _____
4. 6 × 10 = _____
5. 5 × 5 = _____
6. 4 × 3 = _____

B. Circle the correct unit of measurement.

1. Rashi's house is just 2 kilometres/ centimetres away from her school.
2. The weight of Pranjal's school bag is 3 centimetres/ kilograms.
3. The capacity of Anuj's water bottle is 1 litre/millilitre.

C. Write the correct answer in the blank.

1. The fifth month of the year _____
2. The month after March _____
3. We celebrate Children's Day in _____

D. Complete the given pattern of numbers.

1. 1 3 5 7 _____ _____ _____
2. 4 8 12 16 _____ _____ _____
3. 10 20 30 40 _____ _____ _____

Teacher's Signature: _____ Remarks: _____

Worksheet 1

A. Put >, < or = in the ◯.

1. 111 ◯ 99
2. 30 ◯ 108
3. 147 ◯ 174
4. 156 ◯ 156
5. 170 ◯ 129
6. 128 ◯ 188
7. 191 ◯ 191
8. 123 ◯ 103
9. 105 ◯ 150
10. 164 ◯ 164

B. Write in increasing order.

1. 82, 89, 85, 81 ☐ < ☐ < ☐ < ☐
2. 140, 134, 143, 103 ☐ < ☐ < ☐ < ☐
3. 187, 156, 112, 172 ☐ < ☐ < ☐ < ☐

C. Write in decreasing order.

1. 27, 81, 54, 92 ☐ > ☐ > ☐ > ☐
2. 199, 109, 190, 119 ☐ > ☐ > ☐ > ☐
3. 125, 157, 172, 122 ☐ > ☐ > ☐ > ☐

Teacher's Signature: _____ Remarks: _____

Worksheet 2

A. What is in the ones place of each number?

1. 218 _____
2. 394 _____
3. 567 _____

B. What is in the tens place of each number?

1. 440 _____
2. 724 _____
3. 578 _____

C. What is in the hundreds place of each number?

1. 165 _____
2. 427 _____
3. 689 _____

D. Write the place values of the bold digits.

1. **1**34 = _____
2. 27**0** = _____
3. **5**18 = _____
4. 8**4**9 = _____
5. **4**06 = _____
6. 36**9** = _____

E. Write the numbers in expanded form.

1. 134 = _____
2. 953 = _____
3. 644 = _____
4. 497 = _____
5. 528 = _____
6. 283 = _____

F. Write the numbers in standard form.

1. 300 + 40 + 2 = _____
2. 500 + 90 + 7 = _____
3. 700 + 0 + 1 = _____
4. 500 + 80 + 9 = _____
5. 600 + 50 + 0 = _____
6. 400 + 90 + 9 = _____

Teacher's Signature: _____ Remarks: _____

Worksheet 1

A. Fill in the boxes.

1. 200 + 600 = _____
2. 300 + 300 = _____
3. 250 + 400 = _____
4. 300 + 3 = _____
5. 476 + 500 = _____
6. 605 + 220 = _____
7. 350 + 540 = _____
8. 750 + 30 = _____

B. Find the sum.

1.

	H	T	O
	1	9	0
+	2	0	2

_____

2.

	H	T	O
	3	0	5
+	6	0	4

_____

3.

	H	T	O
	4	1	8
+	5	6	1

_____

4.

	H	T	O
	8	2	4
	1	2	2
+		4	6

_____

5.

	H	T	O
	7	1	3
		5	5
+			8

_____

6.

	H	T	O
	8	2	1
		3	4
+			5

_____

Teacher's Signature: _____

Remarks: _____

Worksheet 2

A. Tick (✓) the correct option.

1. 10 + 86 = _____.

   a. 96 ☐ b. 76 ☐ c. 66 ☐

2. 100 more than 277 is _____.

   a. 772 ☐ b. 377 ☐ c. 378 ☐

B. Word problems.

1. Anil read 135 pages of the English Reader and 128 pages of the Hindi Reader. How many pages did he read in all?

   _____

2. Sushma has 138 bangles and Sudha has 152 bangles. How many bangles do they have in all?

   _____

C. Add.

1.

	T	O
	9	8
+	8	0

_____

2.

	T	O
	8	0
+	3	0

_____

3.

	T	O
	4	7
+	5	5

_____

4.

	H	T	O
	9	2	8
+			1

_____

5.

	H	T	O
	6	1	0
+	2	6	5

_____

6.

	H	T	O
	3	0	9
+	5	9	0

_____

Teacher's Signature: _____ Remarks: _____

Worksheet 1

A. Tick (✓) the correct option.

1. When you subtract 1 from 52, the answer is _____.

   a. 42 ☐ b. 51 ☐ c. 52 ☐

2. When you subtract 0 from 70, the answer is _____.

   a. 70 ☐ b. 69 ☐ c. 71 ☐

3. 3 tens can be exchanged for _____.

   a. 2 tens 9 ones ☐ b. 2 tens 10 ones ☐ c. 2 tens 11 ones ☐

B. Fill in the boxes.

1. 17 – 0 = ☐
2. 49 – 1 = ☐
3. 75 – 75 = ☐
4. 71 – 1 = ☐
5. 31 – 0 = ☐
6. 88 – 88 = ☐
7. 90 – 0 = ☐
8. 52 – 52 = ☐
9. 65 – 1 = ☐

C. Match the columns.

1. 20 – 10	a. 55
2. 80 – 30	b. 5
3. 75 – 20	c. 10
4. 51 – 20	d. 50
5. 45 – 40	e. 31

Teacher's Signature: _____ Remarks: _____

Worksheet 2

Solve.

1.

	T	O
	8	1
–		9

2.

	T	O
	6	5
–	1	9

3.

	T	O
	6	4
–	6	3

4.

	T	O
	9	3
–		7

5.

	T	O
	8	1
–	1	7

6.

	T	O
	9	8
–	4	9

7.

	T	O
	6	6
–	2	8

8.

	T	O
	5	6
–		8

9.

	T	O
	3	0
–	1	5

10.

	T	O
	5	3
–	2	6

11.

	T	O
	8	0
–	2	7

12.

	T	O
	6	5
–	5	5

13.

	T	O
	5	3
–	3	7

14.

	T	O
	8	0
–	6	0

15.

	T	O
	8	5
–	4	8

Teacher's Signature: _____

Remarks: _____

Worksheet 1

A. Solve.

1. 348 + 123 = _____
2. 341 + 145 = _____
3. 147 + 252 = _____
4. 785 + 111 = _____
5. 676 + 213 = _____
6. 234 + 424 = _____
7. 369 + 232 + 305 = _____
8. 248 + 433 + 156 = _____
9. 336 + 285 + 178 = _____
10. 145 + 355 + 320 = _____

B. Solve.

1.

	H	T	O
	1	2	8
+	7	1	3

2.

	H	T	O
	6	4	0
+	2	6	1

3.

	H	T	O
	5	1	5
+	4	3	6

4.

	H	T	O
	3	5	5
+	4	1	1

5.

	H	T	O
	2	4	1
+	3	2	1

6.

	H	T	O
	1	1	4
+	1	0	0

Teacher's Signature: _____

Remarks: _____

Worksheet 2

Solve.

1. Father washed 135 towels, 114 sheets and 130 pillow covers. How many items in all did he wash?

   _____

2. 341 children visited a toy shop on Saturday and 360 visited on Sunday. How many children visited the toy shop?

   _____

3. The children of Class 3B planted 200 rose plants and 110 lily plants. How many trees did they plant in all?

   _____

4. There were 112 books lying on a table. Reeta put 25 more books on the table. How many books are there on the table now?

   _____

5. Anil read 135 pages of the English Reader and 147 pages of the Hindi Reader. How many pages did he read in all?

   _____

6. Rehman had 146 marbles. His father gave him 39 more marbles. How many marbles does Rehman have now?

   _____

Teacher's Signature: _____ **Remarks:** _____

Worksheet 1

A. Solve.

1. 619 – 309 _____
2. 839 – 502 _____
3. 487 – 242 _____
4. 384 – 42 _____
5. 465 – 19 _____
6. 636 – 564 _____
7. 937 – 265 _____
8. 799 – 494 _____
9. 997 – 890 _____
10. 356 – 300 _____
11. 409 – 9 _____
12. 865 – 50 _____
13. 745 – 345 _____
14. 883 – 403 _____

B. Solve.

There are 95 chillies on a plant. 59 chilies fell. How many chillies were left on the plant?

_____

Teacher's Signature: _____ Remarks: _____

Worksheet 2

Solve.

1. Melinda had 240 glass marbles. She lost 49 marbles. How many marbles is she left with now?

   _____

2. There are 480 kids in a preschool. At lunchtime, 252 kids left to go home. How many kids remained?

   _____

3. There were 900 sheep in a sheepfold. 450 sheep are sold by the owner to another farmer. How many sheep does he have now?

   _____

4. A bookshop has 600 novels on its shelves. 450 novels were sold. How many novels were left?

   _____

5. There were 700 people attending a party. 450 people were wearing a red coat. How many people were not wearing a red coat?

   _____

6. Sonu received ₹540 as pocket money. She spent ₹40 on a book. How much money is left with Sonu?

   _____

7. 400 cars can be parked in a parking lot. 270 cars have been parked in it. How many more cars can be parked there?

   _____

Teacher's Signature: _____ **Remarks:** _____