Worksheet 1

A. Circle the odd one out.

1. Pine Deodar Maple
2. Sunflower Aster Magnolia
3. Cactus Agave Mosses
4. Horsetail Lupine Cedar
5. Lupine Mosses Ferns

B. Some fauna of India are given in the box. Search and circle them in wordsearch.

Bison Deer Elk Whales Walrus

W	H	A	L	E	S	Z	X	C	V
A	S	D	F	G	H	D	E	E	R
L	B	I	S	O	N	T	Y	L	U
R	B	N	M	L	K	J	H	K	R
U	K	L	H	G	F	D	E	R	Y
S	B	V	C	X	Z	N	M	K	U
E	A	S	D	F	E	W	E	R	Q

Teacher's Signature: _____ Remarks: _____

Worksheet 2

Answer the following in thoughts cloud.

1. Name two animals that are found in mountains

2. Name two animals that are found in plains

3. Name two animals that are found in Indian Waters

4. Name two animals that are found in Thar

Teacher's Signature: _____ **Remarks:** _____

Worksheet 1

A. Fill in the blanks.

1. Minor cuts include _____, _____ on skin.
2. Accidents can cause _____ and injury.
3. While travelling always reach _____ to avoid last minute rush.
4. Avoid going to _____ places.
5. We should not _____ around the fainted person.

B. Make a poster on safety at school.

Teacher's Signature: _____

Remarks: _____

Worksheet 2

Answer these questions.

1. Write any two general safety rules for COVID.

_____

_____

_____

2. Write some safety protocols that needs to be followed while travelling.

_____

_____

_____

3. Write first aid for minor cuts.

_____

_____

_____

4. Write first aid for insect bite.

_____

_____

_____

5. Write first aid for burns.

_____

_____

_____

Teacher's Signature: _____ **Remarks:** _____

Worksheet 1

A. Some 'weather' related words are given in the box. Search and circle them in the wordsearch.

sun flood storm wind clouds rain winter

C	L	O	U	D	S	S	K	F	N
K	I	D	N	W	Y	S	O	L	Q
S	V	R	A	I	N	T	R	O	U
U	E	W	I	N	T	E	R	O	Z
N	F	G	M	D	S	C	L	D	S
S	T	O	R	M	E	H	E	K	H

B. Draw and colour the land breeze in the box given below.

Teacher's Signature: _____ **Remarks:** _____

Worksheet 2

Identify the image given below and explain.

1. _____

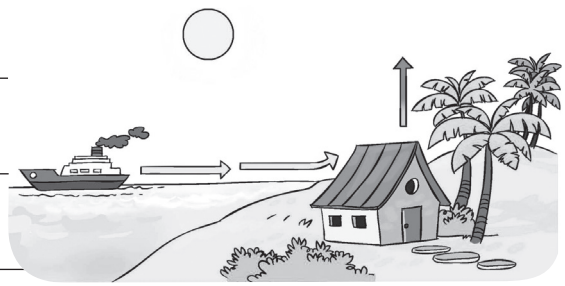

_____

_____

_____

_____

_____

_____

2. _____

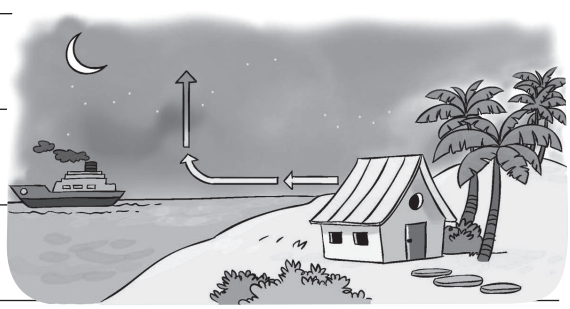

_____

_____

_____

_____

_____

_____

Teacher's Signature: _____ **Remarks:** _____

Worksheet 1

A. Identify the types of energy from the crossword shown below

Heat Sound Electrical
Chemical Atomic Geothermal

R	H	I	U	O	P	R	E	R	B	N	M	V	C	X	Z
H	H	J	L	K	M	N	O	P	E	E	Z	X	C	V	B
E	N	M	A	S	D	F	G	H	I	J	K	L	Q	W	E
A	T	O	M	I	C	G	E	O	T	H	E	R	M	A	L
T	Z	X	C	M	N	B	V	C	X	Z	F	G	H	I	K
L	K	J	H	G	F	D	S	A	P	O	I	U	Y	S	T
C	E	L	E	C	T	R	I	C	A	L	B	H	J	O	A
I	I	O	V	B	V	C	X	Z	G	F	H	U	K	U	D
A	S	D	F	H	J	K	L	M	V	C	X	Z	I	N	F
G	F	C	H	E	M	I	C	A	L	E	F	R	C	D	F

B. What kind of force do you see in the following?

1. A ripe fruit falls down from a tree. _____
2. We are able to walk on the ground due to this force. _____
3. This force helps to light a matchstick. _____
4. Using this force, cranes lift heavy objects made of iron. _____

Teacher's Signature: _____ Remarks: _____

Worksheet 2

Answer the following questions.

1. What do you understand by gravitational force?

_____

_____

_____

2. What do you understand by muscular force?

_____

_____

_____

3. What do you understand by mechanical force?

_____

_____

_____

4. What do you understand by frictional force?

_____

_____

_____

5. What can force do? List them.

_____

_____

_____

Teacher's Signature: _____ **Remarks:** _____

Worksheet 1

Fill in the names of any three solids, liquids and gases in the empty boxes.

SOLIDS

LIQUIDS

GASES

Teacher's Signature: _____ **Remarks:** _____

Worksheet 2

Answer these questions.

1. Define solute and solvent.

2. What are solutions? Give one example.

3. What is matter?

4. Give some characteristics of gases?

Teacher's Signature: _____ **Remarks:** _____

Worksheet 1

Write a short note on the following.

1. Air pollution

2. Water pollution

3. Land pollution

Teacher's Signature: _____ **Remarks:** _____

Worksheet 2

Identify the images and name the kind of pollution.

1.

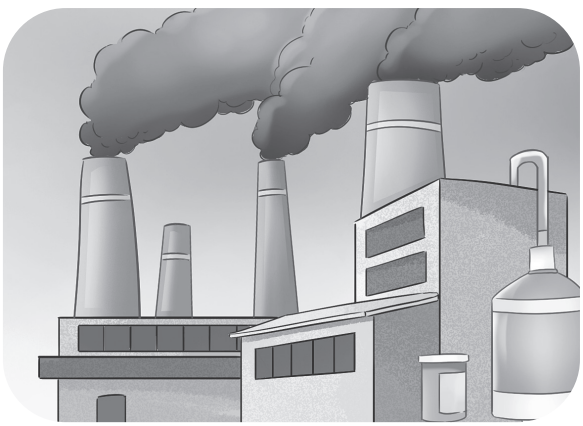

_____

2.

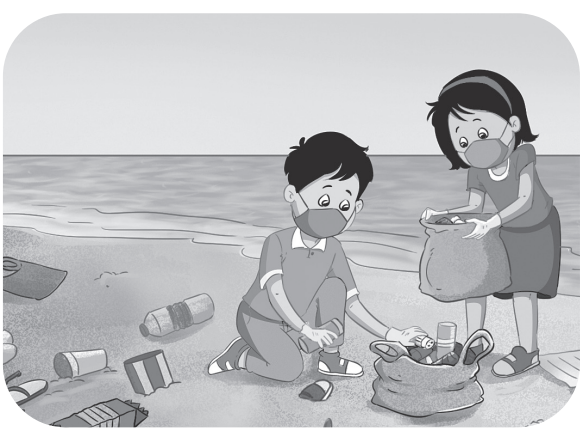

_____

3.

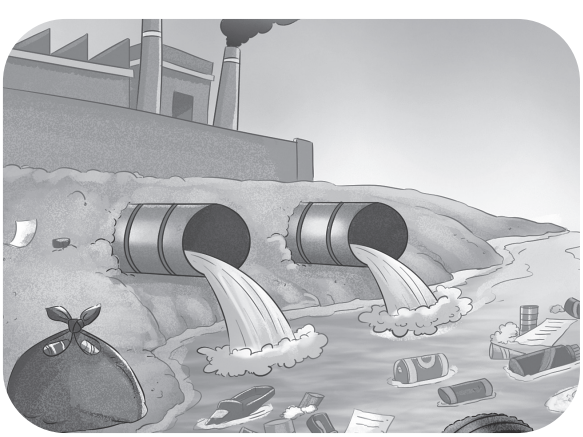

_____

Teacher's Signature: _____ Remarks: _____