Worksheet 1

A. Match the columns.

1. Asia	•	•	a. states
2. 28	•	•	b. India's location
3. 8	•	•	c. representatives
4. elections	•	•	d. Governor
5. state government	•	•	e. Union Territories

B. Fill in the blanks. Choose options from the brackets.

1. India lies in _____. (Asia/South America)
2. There are _____ states in India. (28/29)
3. India selects its own _____ through the process of elections. (leaders/singers)
4. There are _____ layers of the government in India. (two/three)
5. The _____ government makes laws for the whole country. (state/central)

C. Complete the table.

State	Capital
Rajasthan	
	Kohima
Maharashtra	
	Kolkata
Kerala	

Teacher's Signature: _____ Remarks: _____

Worksheet 2

A. Write true or false.

1. In terms of land area, Rajasthan is the smallest state.
2. The central government ensures the safety and the welfare of the country's citizens.
3. Each state of India does not elect its own government.
4. The Union Territories are governed by the central government.
5. Port Blair is the capital of Andaman and Nicobar Islands.

B. Look at the map* given below. Answer the following questions.

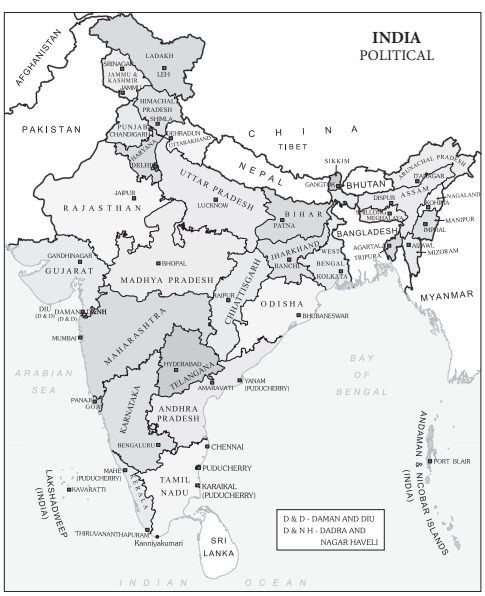

1. Name the country that lies to the north-western part of India.

   P ___ K ___ S ___ A ___

2. Name the capital of the largest state of India in terms of land area.

   ___ A ___ P ___ R

3. Name a state that lies in central India.

   ___ A ___ H Y ___ P ___ A ___ E ___ H

4. Name the water body that lies to the southern part of India.

   ___ N D ___ ___ N O C ___ ___ N

5. Name the state of India whose capital is Bhubaneswar.

   O ___ I ___ H ___

C. Find and circle the names of six states in the wordsearch.

Q	M	I	Z	O	R	A	M	O	J
A	T	A	D	E	P	Q	N	F	H
K	S	R	I	F	D	E	R	Y	A
E	W	B	K	A	D	F	V	I	R
R	X	S	I	K	K	I	M	O	K
A	N	Y	C	D	F	N	Q	P	H
L	B	C	H	H	A	U	T	I	A
A	V	K	Q	W	H	D	P	D	N
F	T	X	O	I	V	N	M	V	D
R	A	J	A	S	T	H	A	N	I

ASSAM
JHARKHAND
MIZORAM
KERALA
SIKKIM
RAJASTHAN

*Map not to Scale.

Teacher's Signature: _____ **Remarks:** _____

Worksheet 1

A. Fill in the missing letters.

1. Basant Panchami marks the beginning of ___ P ___ ___ ___ ___.
2. The festival of N ___ ___ ___ ___ ___ ___ marks the Parsi New Year.
3. Bihu is the harvest festival of ___ S ___ ___ ___.
4. ___ ___ A ___ is the harvest festival of Kerala.
5. ___ ___ T ___ ___ ___ is a dance form of northern India.

B. Match the columns.

1. Pongal	●	● i.	National festival
2. Teacher's Day	●	● ii.	Kerala
3. Independence Day	●	● iii.	Gujarat
4. Kathakali	●	● iv.	5 September
5. Garba	●	● v.	Tamil Nadu

C. Find and the circle the names of Indian dance forms in this word search.

S	I	G	I	D	D	H	A	C	F
A	T	A	D	E	P	Q	N	F	K
K	S	R	I	F	D	E	R	Y	A
L	W	B	K	A	D	F	V	I	T
A	X	A	T	O	Z	X	B	O	H
O	N	Y	C	D	F	N	Q	P	A
T	B	C	H	H	A	U	T	I	K
I	D	Z	Q	W	H	D	P	D	A
C	A	X	O	I	V	N	M	V	L
K	A	T	H	A	K	E	V	N	I

KATHAK
GARBA
GIDDHA
KATHAKALI
CHHAU

Teacher's Signature: _____ Remarks: _____

Worksheet 2

A. Find words in the lesson with these meanings.

1. this special feast is prepared on Onam _____
2. festivals celebrated to mark the growing and cutting of crops _____
3. this Indian classical dance form evolved from a dance practised in temples _____
4. the two kinds of Indian dance forms _____
5. a popular folk dance form of Gujarat _____

B. Answer these questions.

1. Write the names of any two harvest festivals of India.

_____

2. Write the names of any two Indian classical dance forms.

_____

3. Why do we celebrate national festivals?

_____

4. How do we celebrate Raksha Bandhan?

_____

5. How is Garba performed in Gujarat?

_____

C. Circle the Indian folk dance forms.

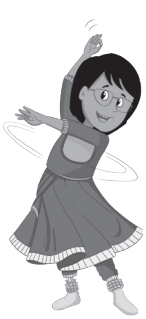

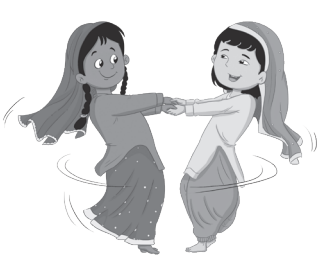

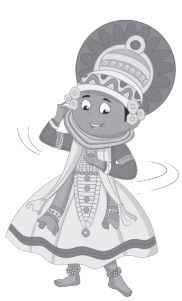

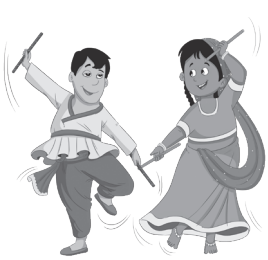

Teacher's Signature: _____ Remarks: _____

Worksheet 1

A. Find and circle the names of different means of communication in the word search.

S	N	E	W	S	P	A	P	E	R	G	Z
A	T	W	D	E	P	Q	N	M	A	T	F
N	S	U	I	C	A	E	R	A	C	E	Q
L	W	G	S	A	D	F	V	I	I	L	T
A	X	B	T	O	Z	X	B	L	F	E	L
N	N	Y	C	D	F	N	P	A	I	P	B
T	M	A	G	A	Z	I	N	E	C	H	V
I	D	Z	Q	W	H	D	P	D	E	O	S
C	A	X	O	I	V	N	M	V	D	N	M
I	N	L	A	N	D	L	E	T	T	E	R

TELEPHONE
INLAND LETTER
MAGAZINE
EMAIL
NEWSPAPER

B. Fill in the blanks.

1. The sending and receiving of _____ is known as communication.
2. _____ _____ is used in case of faster delivery of letters and parcels.
3. A _____ is the fastest means of communication.
4. A _____ machine is connected to a telephone line.
5. Newspapers and radio are examples of _____ communication.

C. Look at the picture. Answer the questions.

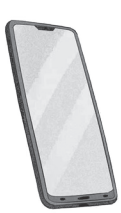

1. Write any two uses of smartphones.
2. How do you read newspapers, magazines and books on a smartphone?

Teacher's Signature: _____ Remarks: _____

Worksheet 2

A. Answer these questions.

1. What is communication?
2. Name the two types of communication.
3. Write the full form of SMS.
4. What is an email?
5. What is mass communication?

B. Match the columns.

1. Signs and sounds	i. Telephone line
2. India Post	ii. Mass communication
3. Smartphone	iii. Early humans
4. Fax machine	iv. Mini-computer
5. Newspapers and magazines	v. Indian postal service

C. Circle the means of personal communication.

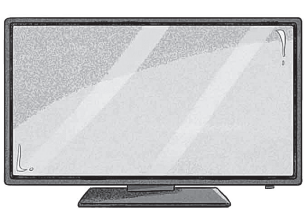

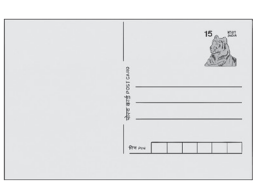

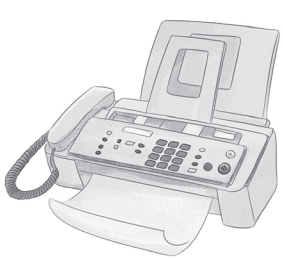

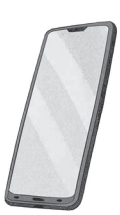

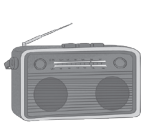

Teacher's Signature: _____ Remarks: _____

Worksheet 1

A. Write true or false.

1. There are three types of means of transport. _____
2. Road is a type of land transport. _____
3. Trains move on road. _____
4. Bullock carts are commonly used in cities. _____
5. An aeroplane is a very fast means of transport. _____

B. Find and circle the names of five means of transport in the wordsearch.

S	C	M	O	T	E	R	E	A	A
R	B	O	A	T	S	F	E	V	E
I	E	T	C	R	O	R	U	Z	R
X	A	O	B	A	O	T	T	B	O
Y	C	R	O	I	C	C	B	I	P
S	J	C	L	N	R	L	K	C	L
K	F	Y	Y	Q	C	B	E	Y	A
U	N	C	H	I	P	S	S	C	N
E	R	L	Y	F	P	A	S	L	E
S	T	E	A	M	E	R	N	E	L

MOTORCYCLE

TRAIN

AEROPLANE

STEAMER

BOAT

C. Write L for land transport. Write W for water transport. Write A for air transport.

1. Bus: _____
2. Truck: _____
3. Ship: _____
4. Helicopter: _____
5. Bicycle: _____

Teacher's Signature: _____ **Remarks:** _____

Worksheet 2

A. Unscramble the letters to complete the sentences.

1. People RATVEL everyday for work, education and so on.
2. Land, air and ATWER are the three means of transport.
3. RAINST run on railway tracks.
4. Bullock carts are commonly used in LLIVAGES.
5. A COPTERHELI carries a few people.

B. Look at the pictures. Name the vehicles.

1. 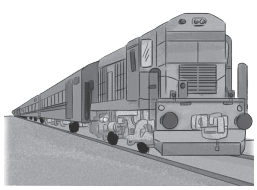 _____

2. 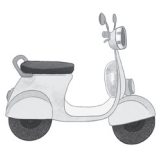 _____

3. 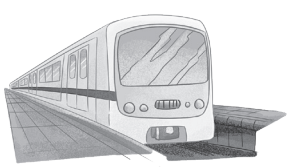 _____

4. 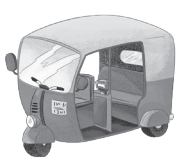 _____

5. 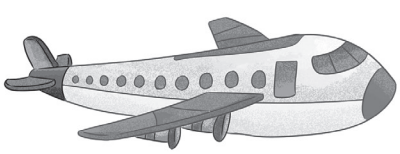 _____

C. Write **true** or **false**.

1. Camels pull carts and carry people in deserts. _____
2. Elephants are used in forests. _____
3. Aeroplanes can carry only a few people. _____
4. Early humans used rafts to travel on water. _____
5. One should always walk on the footpath. _____

Teacher's Signature: _____ **Remarks:** _____

Worksheet 1

A. Fill in the blanks.

1. Resting and relaxing in one's free time is called _____ .
2. Cricket is an _____ game.
3. Badminton is a sport played between two to _____ players.
4. Golf is played with a _____ and a ball.
5. Hide-and-seek is an _____ game.

B. Write **true** or **false**.

1. Games periods help us relax between classes. _____
2. Hopscotch is an outdoor game. _____
3. Neeraj Chopra is associated with golf. _____
4. A football team has 9 members. _____
5. Five stones is a traditional board game. _____

C. Find and circle the odd one out.

1.	racket	ball	shuttlecock
2.	club	ball	spinning top
3.	*gilli*	*danda*	marbles
4.	Neeraj Chopra	Sunil Chhetri	APJ Abdul Kalam
5.	*Babushka* dolls	*Thanjavur* dolls	Ludo

Teacher's Signature: _____ **Remarks:** _____

Worksheet 2

A. Find and circle the names of five games/sports in the wordsearch.

F	K	W	O	Z	E	R	E	S	F
O	M	I	C	T	S	F	M	V	T
O	E	D	A	H	O	R	U	Z	N
T	A	T	R	Y	O	T	T	B	U
B	C	G	O	L	F	C	B	I	L
A	J	C	M	O	R	L	K	C	K
L	F	A	Y	Q	C	B	E	Y	J
L	N	S	H	P	I	T	T	H	U
E	R	F	Y	F	P	A	S	L	Q
Q	W	R	E	S	T	L	I	N	G

FOOTBALL

WRESTLING

PITTHU

GOLF

CAROM

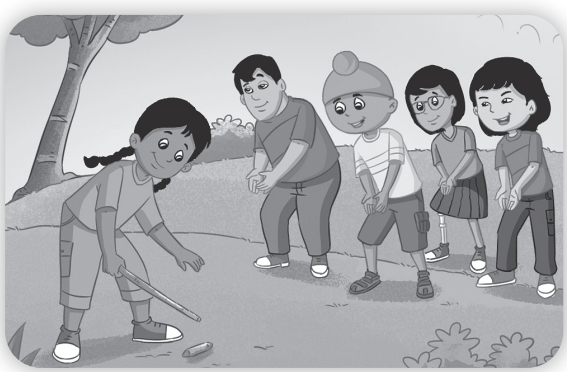

B. Look at the picture. Answer the following questions.

1. Which game is being played here?

_____

_____

2. Write two lines about this game.

_____

_____

C. Write I for indoor game. Write O for outdoor game.

1. Cricket: _____
2. Carom: _____
3. *Chaupar*: _____
4. Hopscotch: _____
5. Kho-kho: _____

Teacher's Signature: _____ **Remarks:** _____

Worksheet 1

A. Fill in the blanks.

1. _____ events that harm living beings and property are called natural disasters.
2. An earthquake is a _____ disaster.
3. During an earthquake people must move to an _____ area.
4. Floods occur mostly when _____ overflow after heavy _____.
5. During floods, vehicles and houses _____.

B. Look at the picture. Answer the following questions.

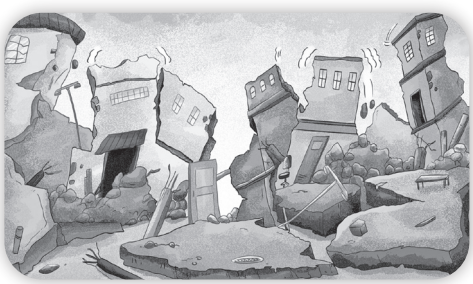

1. Name the natural disaster:

   _____

   _____

2. Name the steps that one must take if trapped inside a building during this natural disaster.

   _____

   _____

C. Answer the following.

1. What is a natural disaster?
2. What is an earthquake?
3. What is a flood?
4. What is a tsunami?
5. What is a drought?

Teacher's Signature: _____ Remarks: _____

Worksheet 2

A. Unscramble the letters to name the natural disasters.

1. QUAKEARTH: _____
2. DSFLOO: _____
3. LONECYC: _____
4. NAMITSU: _____
5. GHTDROU: _____

B. Write Y if it is a natural disaster. Write N if it is not a natural disaster.

1. Power cut: _____
2. Earthquake: _____
3. Breeze: _____
4. Floods: _____
5. Drought: _____

C. List five things you should put in your first-aid kit.

_____

_____

_____

_____

_____

_____

Teacher's Signature: _____ **Remarks:** _____