Worksheet 1

A. Tick (✓) the one which is small. Put a cross (✗) against the big one.

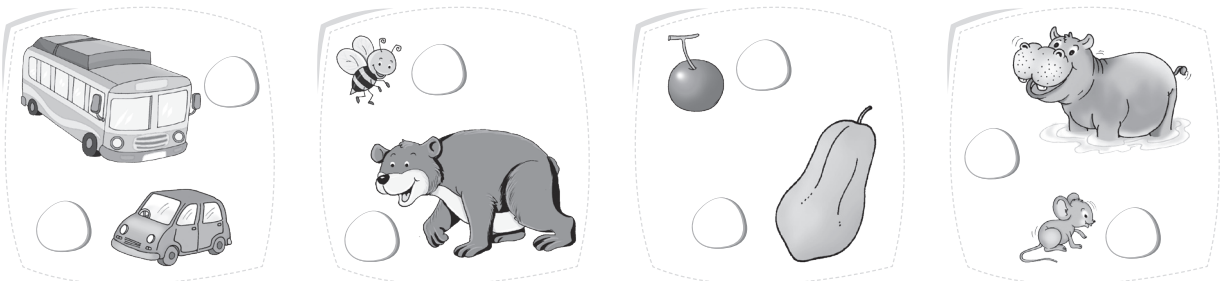

B. Tick (✓) the ones which are short.

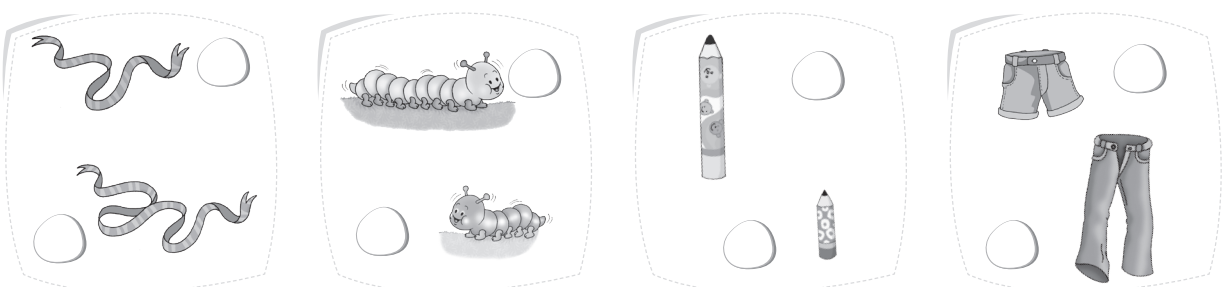

C. Match each picture to its shape.

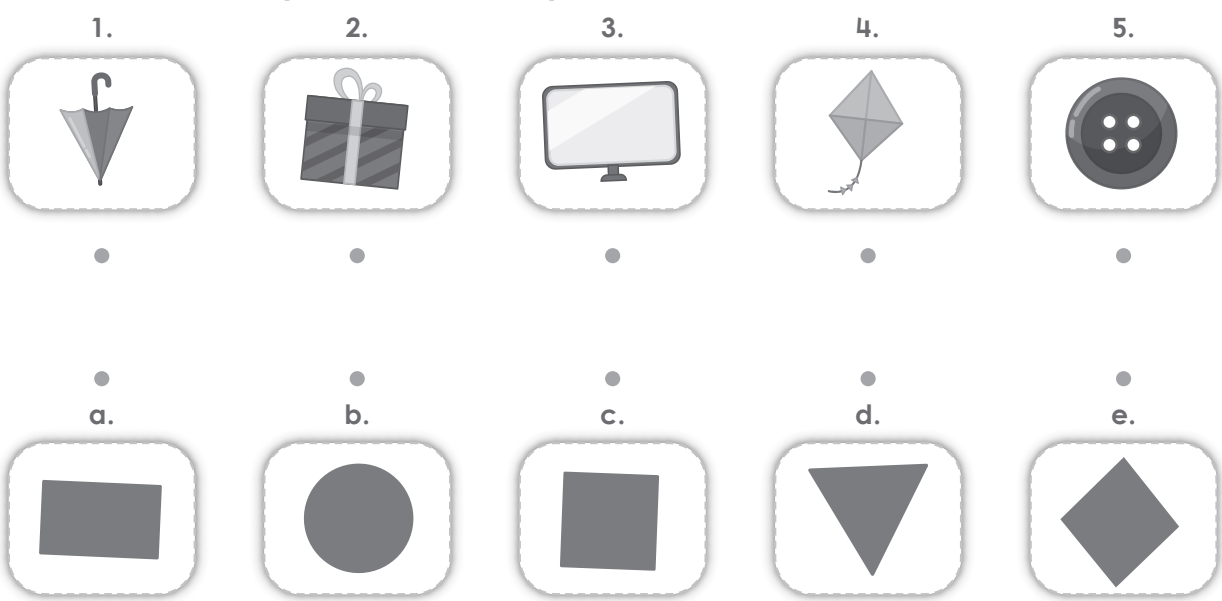

Teacher's Signature: _____ Remarks: _____

Worksheet 2

A. Count and write how many of each kind.

1.

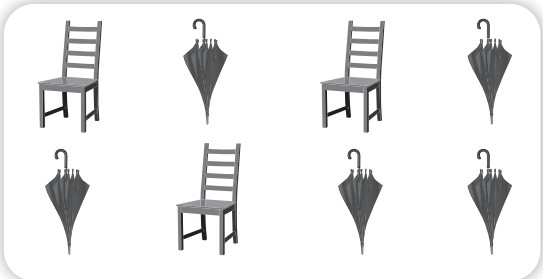

a. There are _____ chairs.

b. There are _____ umbrellas.

2.

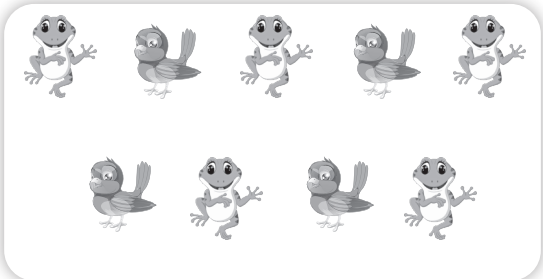

a. There are _____ frogs.

b. There are _____ birds.

B. Draw lines to match the sets of the same number.

1.

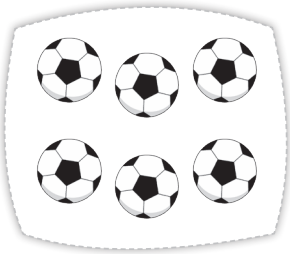

2.

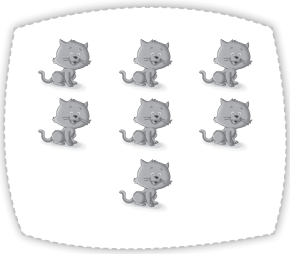

3.

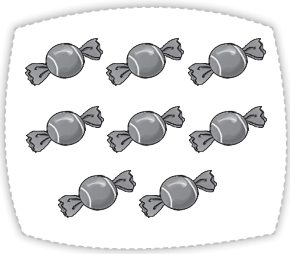

a.

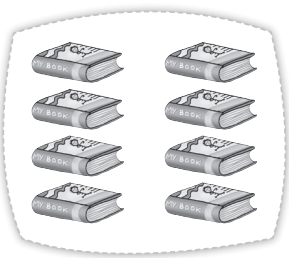

b.

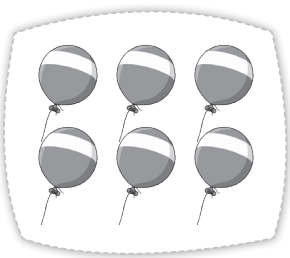

c.

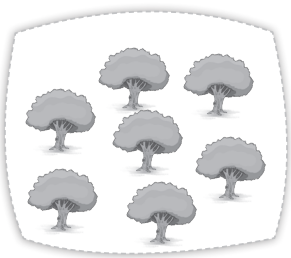

C. Circle the one which is short.

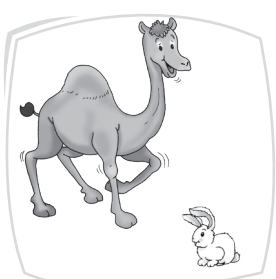

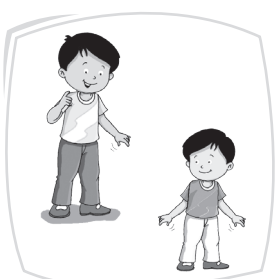

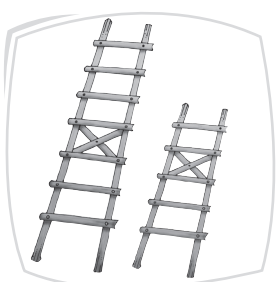

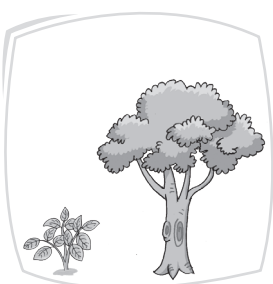

Teacher's Signature: _____

Remarks: _____

Worksheet 1

A. Tick (✓) the correct option.

1. What is the correct spelling of 20?
   a. twoenty ☐ b. twenty ☐ c. tooenty ☐
2. What is the correct spelling of 13?
   a. thriteen ☐ b. threeteen ☐ c. thirteen ☐
3. How many ones are there in 14?
   a. 0 ☐ b. 1 ☐ c. 4 ☐
4. How many ones are there in 20?
   a. 0 ☐ b. 2 ☐ c. 3 ☐
5. How many tens are there in 18?
   a. 0 ☐ b. 1 ☐ c. 8 ☐

B. Match the number name with its number.

1. seventeen •	• a. 15
2. fourteen •	• b. 11
3. eleven •	• c. 14
4. eighteen •	• d. 18
5. fifteen •	• e. 17

C. Write the

	number after	number in between	number before
1.	☐ 4	2 ☐ 4	13 ☐
2.	☐ 7	15 ☐ 17	9 ☐
3.	☐ 6	10 ☐ 12	18 ☐

D. Put >, < or = in the ☐.

1. 11 ☐ 18
2. 13 ☐ 11
3. 18 ☐ 10
4. 20 ☐ 19
5. 6 ☐ 18
6. 15 ☐ 15
7. 7 ☐ 5
8. 16 ☐ 16
9. 18 ☐ 17

Teacher's Signature: _____ Remarks: _____

Worksheet 2

A. Tick (✓) the correct option.

1. What comes before 13?

   a. 14 ☐ b. 15 ☐ c. 12 ☐

2. What comes after 19?

   a. 17 ☐ b. 20 ☐ c. 18 ☐

3. What comes between 18 and 20?

   a. 19 ☐ b. 17 ☐ c. 16 ☐

B. Write the missing numbers.

1. | 1 | | 3 | | |
2. | 4 | 5 | | | |
3. | 15 | | | | |
4. | | 11 | | 13 | |

C. Cross out the smallest number in each line.

1. 5 9 2
2. 18 4 15
3. 15 16 17

D. Cross out the biggest number in each line.

1. 18 19 14
2. 11 7 0
3. 13 10 18

Teacher's Signature: _____ Remarks: _____

Worksheet 1

A. Tick (✓) the correct option.

1. 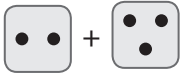 =

   a. 6 ☐ b. 5 ☐ c. 4 ☐

2. 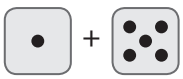 =

   a. 6 ☐ b. 8 ☐ c. 9 ☐

3. 1 more than 6 is

   a. 7. ☐ b. 9. ☐ c. 8. ☐

B. Fill in the blanks to make 8.

1. 4 and _____
2. 3 and _____
3. 2 and _____
4. 1 and _____

C. Add and write.

1. 3 + 1 = ☐
2. 8 + 1 = ☐
3. 6 + 0 = ☐
4. 1 + 7 = ☐
5. 0 + 1 = ☐
6. 1 + 4 = ☐

D. Solve.

1. 1 + 1 = _____
2. 1 + 2 = _____
3. 1 + 3 = _____
4. 1 + 4 = _____
5. 1 + 5 = _____
6. 1 + 6 = _____

E. Solve.

1. Reeta had 3 stamps. Nanda gave her 2 more stamps. How many stamps does she have now?

   3 + 2 = _____

2. Suresh has 4 caps and Ali has 2 caps. How many caps do they have in all?

   4 + 2 = _____

Teacher's Signature: _____ Remarks: _____

Worksheet 2

A. Tick (✓) the correct option.

1. 3 + 2 = ◯ + 3 is

   a. 2 ☐ b. 3 ☐ c. 5 ☐

2. 5 + ◯ = 2 + 5 is

   a. 5 ☐ b. 2 ☐ c. 6 ☐

B. Solve.

1. 2 + 6 = _____
2. 2 + 7 = _____
3. 3 + 3 = _____
4. 3 + 4 = _____
5. 3 + 5 = _____
6. 3 + 6 = _____

C. Add by counting forwards on the number line.

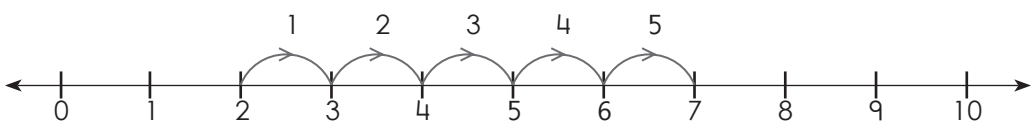

2 + 5 = 7

Starting at 4	Starting at 6	Starting at 5
1. 4 + 2 = _____	4. 6 + 1 = _____	7. 5 + 1 = _____
2. 4 + 4 = _____	5. 6 + 4 = _____	8. 5 + 5 = _____
3. 4 + 3 = _____	6. 6 + 3 = _____	9. 5 + 3 = _____

D. Solve.

1. Roma has 3 dolls. Mother gives her 3 more. How many dolls does Roma have now?

   3 + 3 = _____

2. Ivan had 6 erasers. He bought 3 more erasers. How many erasers does he have now?

   6 + 3 = _____

Teacher's Signature: _____ Remarks: _____

Worksheet 1

A. Subtract by counting backwards on the number line.

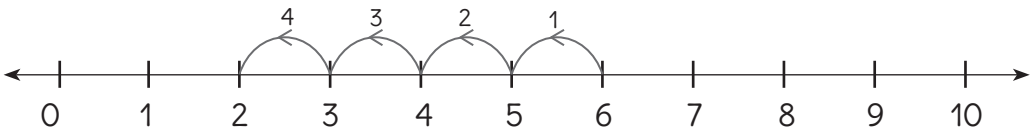

6 – 4 = 2

Starting at 4

1. 4 – 1 = _____
2. 4 – 3 = _____
3. 4 – 4 = _____

Starting at 5

4. 5 – 2 = _____
5. 5 – 5 = _____
6. 5 – 4 = _____

Starting at 6

7. 6 – 3 = _____
8. 6 – 5 = _____
9. 6 – 1 = _____

B. Fill in the blanks.

1. 6 – 1 = _____
2. 7 – 1 = _____
3. 3 – 0 = _____
4. 9 – 0 = _____
5. 5 – 5 = _____
6. 7 – 7 = _____
7. 6 – 6 = _____
8. 3 – 1 = _____
9. 9 – 0 = _____

C. Subtract.

1. 1 – 0 = ☐
2. 2 – 0 = ☐
3. 3 – 0 = ☐
4. 4 – 0 = ☐

D. Cross (✗) out and subtract.

1.

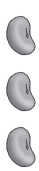

3 – 1 = _____

2.

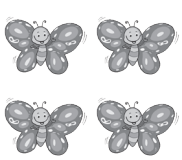

4 – 3 = _____

3.

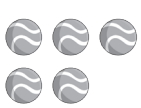

5 – 2 = _____

E. Solve.

1. Surendra had 5 pencils. He lost 4 pencils. How many pencils are left with him?

   5 – 4 = _____

2. Manish had 8 toffees. He gave 6 toffees to his sister. How many toffees are left with Manish?

   8 – 6 = _____

Teacher's Signature: _____ Remarks: _____

Worksheet 2

A. Subtract by counting backwards on the number strip.

1. 8 – 6 = ◯
2. 5 – 2 = ◯
3. 9 – 1 = ◯

0	1	2	3	4	5	6	7	8	9	10
0	1	2	3	4	5	6	7	8	9	10
0	1	2	3	4	5	6	7	8	9	10

B. Subtract by counting backwards on the number strip.

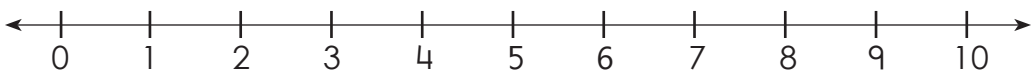

1. 9 – 7 = ◯
2. 6 – 3 = ◯
3. 9 – 3 = ◯
4. 10 – 9 = ◯

C. Subtract.

1. 1 – 0 = ◯
2. 2 – 1 = ◯
3. 3 – 2 = ◯
4. 4 – 3 = ◯
5. 5 – 4 = ◯
6. 6 – 5 = ◯

D. Cross (✗) out and subtract.

1.

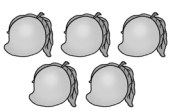

5 – 4 = ____

2.

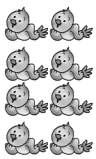

8 – 2 = ____

3.

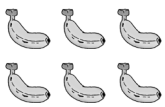

6 – 5 = ____

E. Solve.

1. Malika has invited 4 friends to her home. 2 have come. How many more have to come?

   4 – 2 = ____

2. There are 8 idlis in a plate. 3 were eaten. How many are left?

   8 – 3 = ____

Teacher's Signature: _____ Remarks: _____

Worksheet 1

A. Tick (✓) the correct option.

1. Which is the correct spelling of 40?

   a. fourty ☐ b. forty ☐ c. fouty ☐

2. How many tens are there in forty?

   a. 40 ☐ b. 4 ☐ c. 0 ☐

3. How many ones are there in thirty-one?

   a. 3 ☐ b. 30 ☐ c. 1 ☐

B. Write the number name for the given number.

1. 30 – _____
2. 41 – _____
3. 43 – _____

C. Circle the smallest number.

1. 46 36 48
2. 36 49 29

D. Colour the biggest number red and the smallest number blue.

1. (27) (17) (37)
2. (24) (20) (38)

E. Write the missing numbers.

1.

33	34			

2.

22				26

3.

46		48	49	

4.

8		10		12

5.

12	13			

6.

40		42	43	

F. Tick (✓)

1.

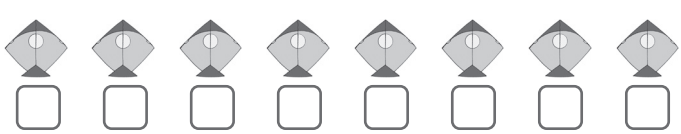

The fourth kite.

2.

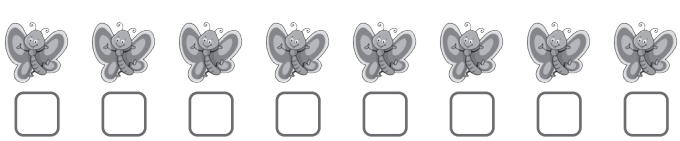

The seventh butterfly.

Teacher's Signature: _____ Remarks: _____

Worksheet 2

A. Tick (✓) the correct option.

1. What comes after 49?
   a. 48 ☐ b. 50 ☐ c. 47 ☐
2. What comes before 40?
   a. 40 ☐ b. 39 ☐ c. 38 ☐

B. Write the

	number before		number in between				number after	
1.		39	19		21		48	
2.		50	33		35		15	
3.		28	40		42		29	

C. Count the number of beads on the abacus. Write the number shown on the abacus.

1. Tens Ones
2. Tens Ones
3. Tens Ones
4. Tens Ones

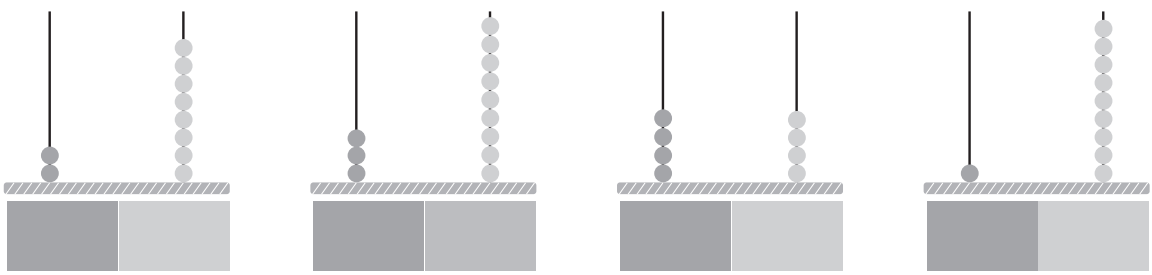

D. Put >, < or = in the ☐.

1. 38 ☐ 37
2. 29 ☐ 27
3. 40 ☐ 20
4. 27 ☐ 39
5. 15 ☐ 15
6. 26 ☐ 30

E. Write the numbers from the smallest to the biggest.

1. 24 23 20 29 ☐ ☐ ☐ ☐
2. 44 28 34 39 ☐ ☐ ☐ ☐

F. Write the numbers from the biggest to the smallest.

1. 33 21 32 8 ☐ ☐ ☐ ☐
2. 21 44 45 20 ☐ ☐ ☐ ☐

Teacher's Signature: _____ Remarks: _____

Worksheet 1

A. Add and match with the answer.

1. 10 + 3 •
2. 16 + 3 •
3. 8 + 6 •
4. 5 + 7 •
5. 17 + 1 •

• a. 19
• b. 13
• c. 18
• d. 12
• e. 14

B. Solve.

1.
	1	3
+		5

2.
	1	5
+		4

3.
	1	2
+		7

4.
	1	4
+		5

C. Subtract.

1.
	4	5
–		4

2.
	3	4
–		2

3.
	3	3
–		2

4.
	4	2
–		0

D. Solve.

1. There are 12 boys and 13 girls in a playground. How many children are there in all?
2. Mummy made 17 sandwiches. Malika and Tanu ate 7. How many sandwiches are left?
3. Rohan had 80 toffees. He distributed 30. How many toffees does he have now?

Teacher's Signature: _____ Remarks: _____

Worksheet 2

A. Add and circle the correct answer.

1. 40 and 10 — 60 / 50
2. 30 and 30 — 30 / 60
3. 40 and 20 — 60 / 80
4. 40 and 60 — 80 / 100
5. 10 and 10 — 20 / 50
6. 20 and 20 — 40 / 70

B. Add.

1.
	4	5
+	2	4

_____

2.
	3	4
+	4	5

_____

3.
	3	3
+	2	2

_____

4.
	4	2
+	3	6

_____

C. Subtract.

1.
	2	8
–	1	6

_____

2.
	4	9
–	1	2

_____

3.
	5	7
–	3	4

_____

4.
	6	9
–	3	7

_____

D. Solve.

1. Neha had 55 flowers. Anil gave her 20 more. How many flowers does she have now?
2. Mini bought 46 pencils. She gave away 14 to her friends. How many pencils are left?
3. There are 27 butterflies in a garden. 12 flew away. How many butterflies are left in the garden now?
4. Maya had 26 erasers. Mummy gave her 10 more. How many erasers does Maya have in all?

Teacher's Signature: _____ Remarks: _____