ICSE Geography

Class 10

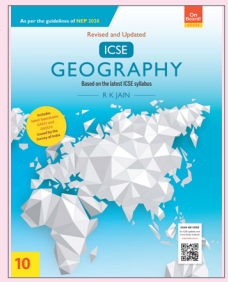

Multiple-Choice Questions

CHAPTER 3: Study of Topographical Sheet No. G43S10

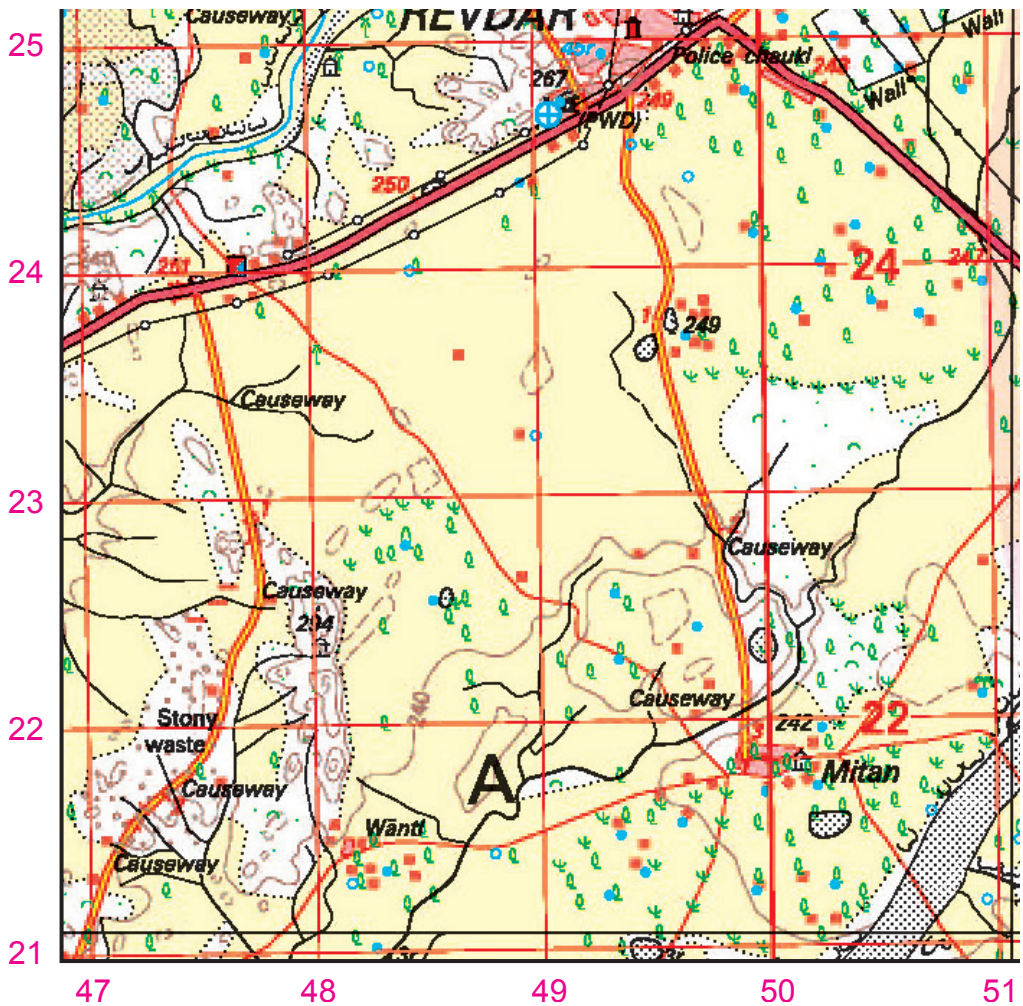

For questions 1, 2 and 3 refer to the map extract given below.

1. The black vertical line along easting 51 is a/an
   a. line of latitude.
   b. line of longitude.
   c. Easting.
   d. Northing.

   Answer: (b) line of longitude.

2. A Causeway is a

a. bridge.
b. feature resembling a bridge.
c. raised metalled road.
d. all of these.

Answer: (c) raised metalled road.

3. The chief occupation of the people living in the area shown in the above map extract is

a. mining.
b. trade.
c. cultivation of crops.
d. fishing.

Answer: (c) cultivation of crops.

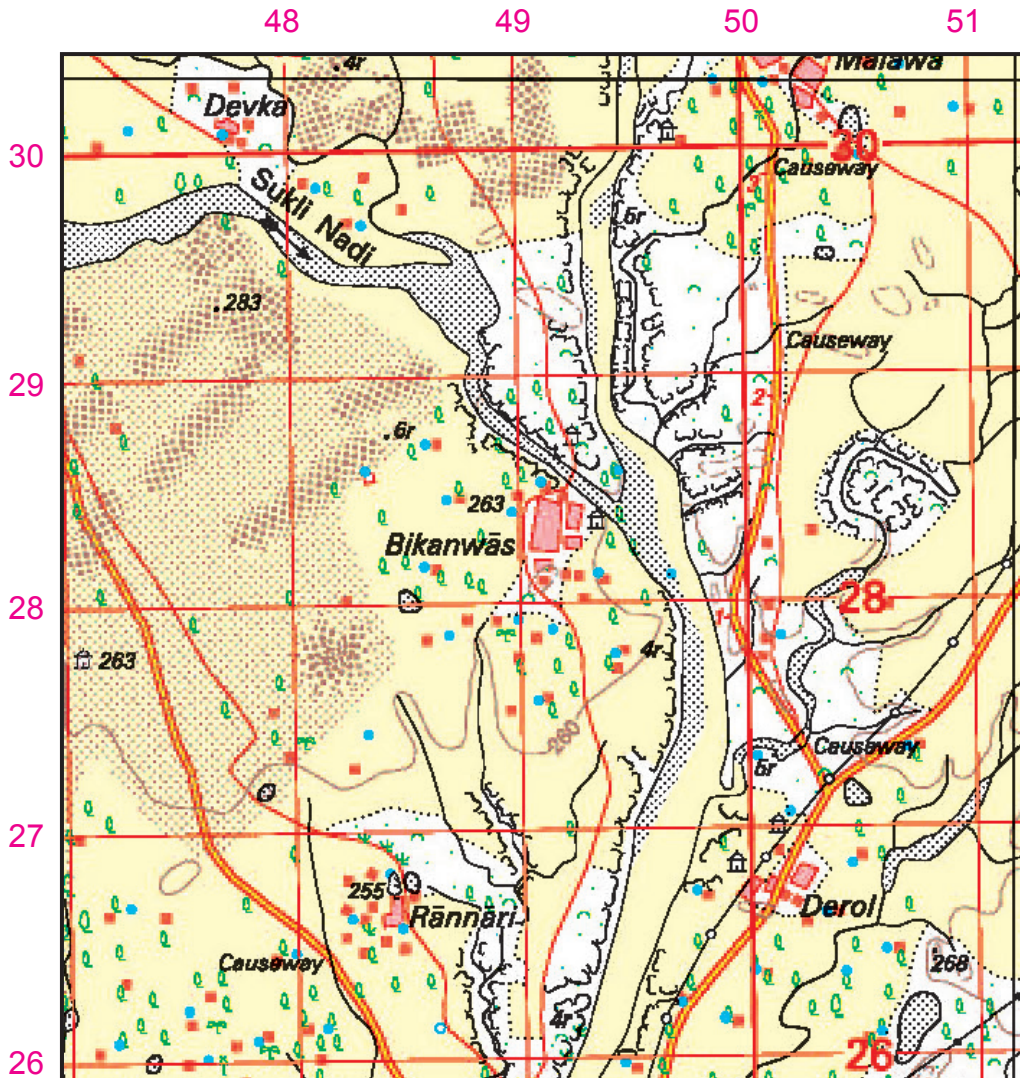

For questions 4 and 5 refer to the map extract given below.

4. The compass direction from Bikanwas to Derol is

a. South-West.
b. North.
c. South-East.
d. West.

Answer: (c) South-East.

5. The black curved lines to the north of the Revdar represents

a. dry streams.
b. sand dunes.

c. broken land.

d. broken ground formed by scarcity of water when water gets evaporated.

Answer: (d) broken ground formed by scarcity of water when water gets evaporated.

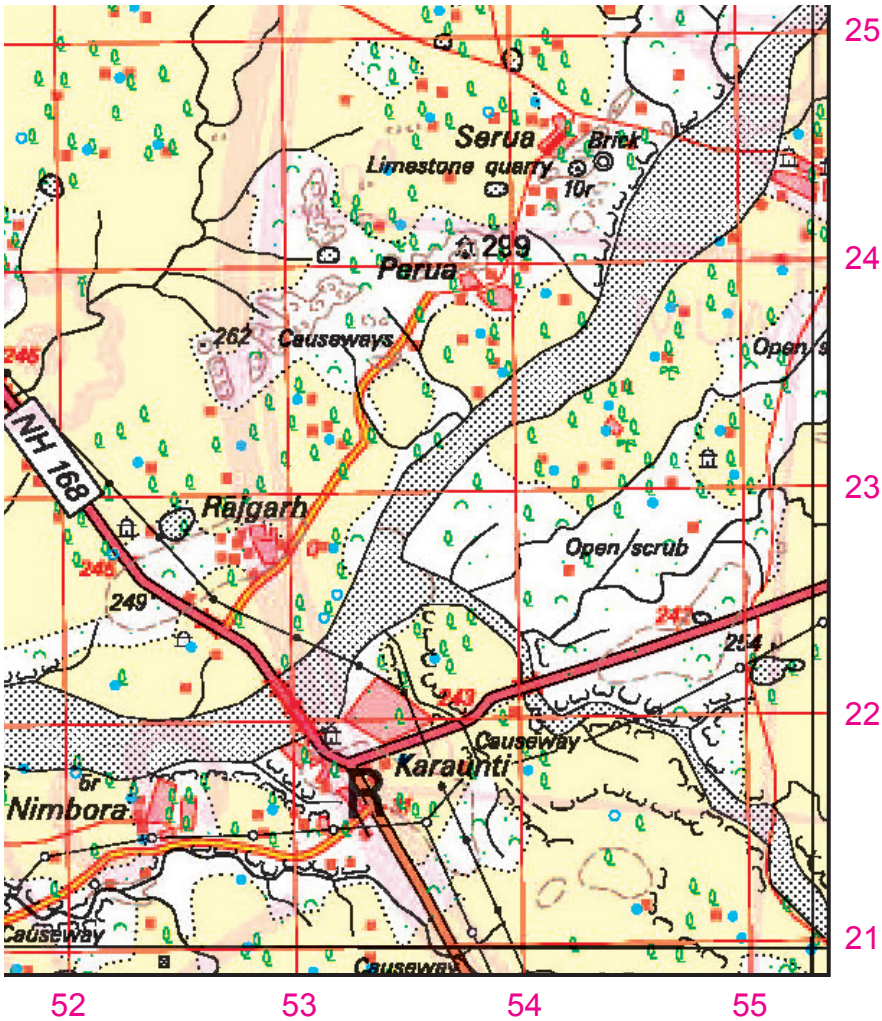

For questions 6, 7 and 8 refer to the map extract given below.

6. A limestone quarry is a place where

a. limestone is baked.

b. limestone is extracted.

c. quicklime from limestone is prepared.

d. none of these.

Answer: (b) limestone is extracted.

7. The type of road transport shown in grid square 5123 is

a. District Road.

b. State Highway.

c. National Highway.

d. None of these.

Answer: (c) National Highway.

8. The type of settlement pattern in grid square 5222 is

a. nucleated.

b. isolated.

c. scattered.

d. none of these.

Answer: (a) nucleated.

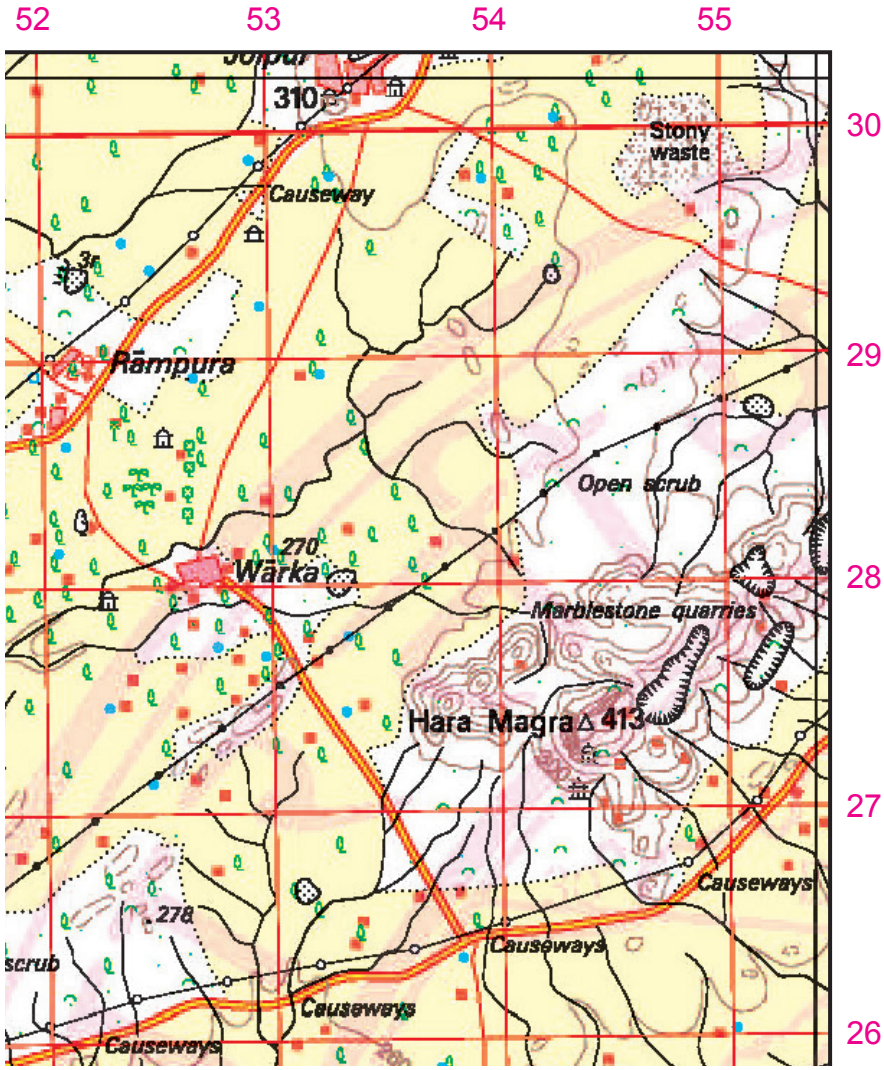

For questions 9 and 10 refer to the map extract given below.

9. The drainage pattern in grid square 5427 is

a. Dendritis. b. Radial. c. Trellised. d. Intermittent.

Answer: (b) Radial.

10. The four-figure grid reference of 'Open Scrub' in the 'north-east' corner of the map is

a. 2854. b. 5428. c. 5248. d. 5842.

Answer: (b) 5428.