Ratna Sagar
...
Always with you!

NEP 2020 & A Textbook of Mathematics 6–8

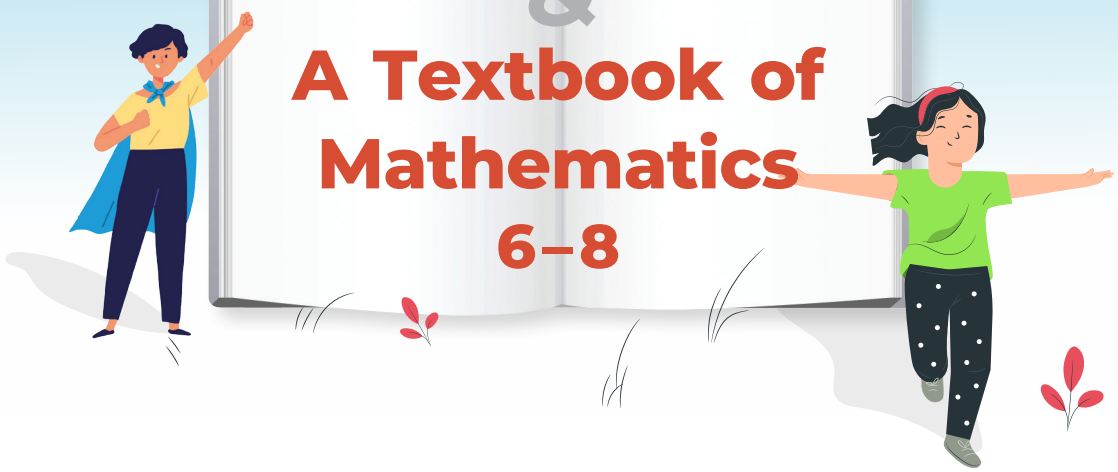

A landmark document, **the National Education Policy 2020 (NEP)** is a framework that emphasizes the holistic development of learners through experiential learning, arming them with twenty-first-century skills.

Ratna Sagar has always been at the forefront whenever any change is introduced by the government, the CBSE, the NCERT or other boards.

We updated our books and provided support for:

- COMMUNICATIVE APPROACH
- NCF (2005) • CCE (2010)
- NEP (2020) • CBA (2021)
- NIPUN BHARAT (2021) • SAFAL (2021)

All our major courses are fully compliant with NEP 2020 guidelines.
Here we present A Textbook of Mathematics 6–8.

NEP NIPUN CBA SAFAL NEP

Some Major Skills & Focus Areas

In A Textbook of Mathematics 6–8

"**Creativity** refers to new ways of seeing or doing things and includes generating new ideas, flexibility, originality, and building on others' ideas."

– 21st Century Skills Handbook by CBSE

Creativity

BK 6 Activities in pp. 268 (Ch 4), 272 (Ch 7), 273 (Ch 10), 275 (Ch 14)

BK 7 Activities in pp. 186, 297 (Ch 6), 300 (Ch 13) 302

BK 8 Activities in pp. 313, 314, 317 (Ch 11), 318 (Ch 12)

Critical Thinking

All HOTS questions & puzzles:

BK 6 pp. 179, 200, 206, 240 (Puzzle)

BK 7 pp. 14, 31, 95, 268 (Puzzle), 271 (Magic Square)

BK 8 pp. 32, 85, 135, 238, 287

BK 6, p. 206 (HOTS)

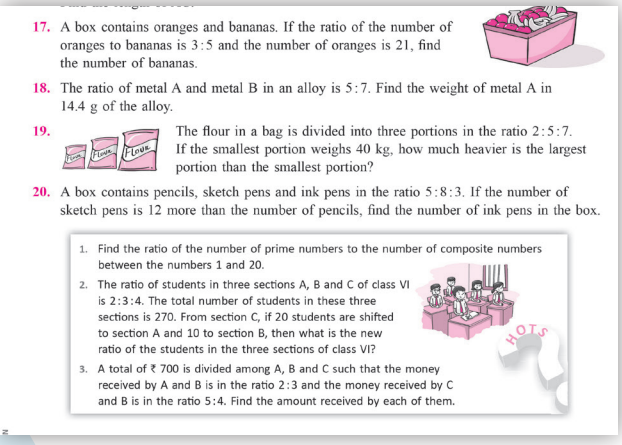

17. A box contains oranges and bananas. If the ratio of the number of oranges to bananas is 3 : 5 and the number of oranges is 21, find the number of bananas.

18. The ratio of metal A and metal B in an alloy is 5 : 7. Find the weight of metal A in 14.4 g of the alloy.

19. The flour in a bag is divided into three portions in the ratio 2 : 5 : 7. If the smallest portion weighs 40 kg, how much heavier is the largest portion than the smallest portion?

20. A box contains pencils, sketch pens and ink pens in the ratio 5 : 8 : 3. If the number of sketch pens is 12 more than the number of pencils, find the number of ink pens in the box.

1. Find the ratio of the number of prime numbers to the number of composite numbers between the numbers 1 and 20.
2. The ratio of students in three sections A, B and C of class VI is 2 : 3 : 4. The total number of students in these three sections is 270. From section C, if 20 students are shifted to section A and 10 to section B, then what is the new ratio of the students in the three sections of class VI?
3. A total of ₹ 700 is divided among A, B and C such that the money received by A and B is in the ratio 2 : 3 and the money received by C and B is in the ratio 5 : 4. Find the amount received by each of them.

HOTS

Critical Thinking is the ability to think clearly and rationally and understand the logical connections between ideas; to analyze facts and come to a conclusion.

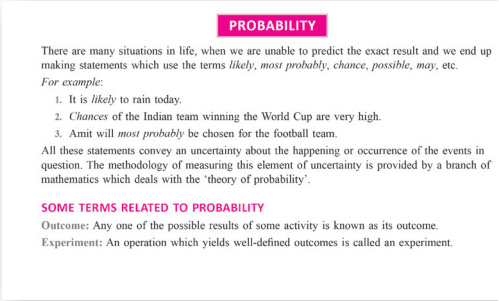

PROBABILITY

There are many situations in life, when we are unable to predict the exact result and we end up making statements which use the terms *likely*, *most probably*, *chance*, *possible*, *may*, etc.

For example:

1. It is *likely* to rain today.
2. *Chances* of the Indian team winning the World Cup are very high.
3. Amit will *most probably* be chosen for the football team.

All these statements convey an uncertainty about the happening or occurrence of the events in question. The methodology of measuring this element of uncertainty is provided by a branch of mathematics which deals with the 'theory of probability'.

SOME TERMS RELATED TO PROBABILITY

Outcome: Any one of the possible results of some activity is known as its outcome.

Experiment: An operation which yields well-defined outcomes is called an experiment.

BK 7, p. 65

Conceptual Understanding refers to an integrated and functional grasp of ideas.

Collaboration

BK 6 pp. 269 (Ac 2), 271 (Ch 6), 274 (Ac 2)

BK 7 pp. 108 (Ac), 111 (Ac), 298 (Ac)

BK 8 pp. 183 (Ac), 206 (Ac), 281 (Project), 316 (Ch 6 & 9)

"**Collaboration** is the ability to effectively work together with others."

– 21st Century Skills Handbook by CBSE

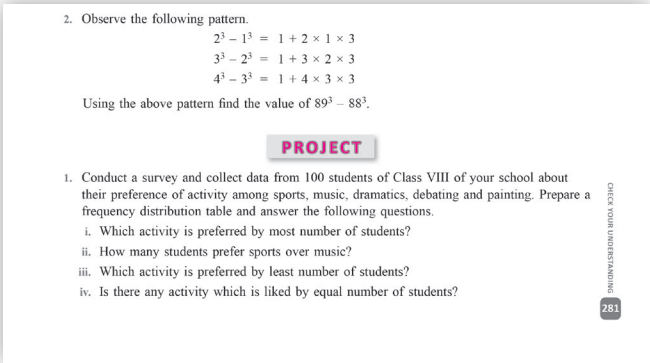

2. Observe the following pattern.

$$2^3 - 1^3 = 1 + 2 \times 1 \times 3$$
$$3^3 - 2^3 = 1 + 3 \times 2 \times 3$$
$$4^3 - 3^3 = 1 + 4 \times 3 \times 3$$

Using the above pattern find the value of $89^3 - 88^3$.

PROJECT

1. Conduct a survey and collect data from 100 students of Class VIII of your school about their preference of activity among sports, music, dramatics, debating and painting. Prepare a frequency distribution table and answer the following questions.
   i. Which activity is preferred by most number of students?
   ii. How many students prefer sports over music?
   iii. Which activity is preferred by least number of students?
   iv. Is there any activity which is liked by equal number of students?

CHECK YOUR UNDERSTANDING 281

BK 8, p. 281

Problem-solving

BK 6 pp. 8 (Ex 1A), 29 (Mental Maths), 170 (Checkpoint) 259

BK 7 pp. 27 (Ex 2A), 47, 68, 95, 282

BK 8 pp. 125 (Ex 7B), 141 (Ex 8B), 183 (Checkpoint), 215 (Mental Maths), 301

Ch = Chapter; Ac = Activity

SKILLS – page 2
FOCUS AREAS – page 3

Application of Knowledge

BK 6 pp. 58 (Ex 3I), 114 (6C/10–11), 132 (Checkpoint/1–3), 162 (Ex 9C)

BK 7 pp. 9 (1A/14–15), 80, 115, 203

BK 8 pp. 34 (Exercise 2B), 90, 156, 210, 227 (4-18)

Conceptual Understanding

BK 6 pp. 43 (More Divisibility Rules), 100 (Prisms & Pyramids)

BK 7 pp. 65 (Probability), 70 (Forming an equation), 111 (Pythagoras theorem), 150 (Simple interest)

BK 8 pp. 146 (GST), 178 (Maps), 232 (Time and work), 261 (Distance-time graph)

Experiential Learning

BK 6 Activities in pp. 175, 267 (Ch 3), 271 (Ch 6), 273 (Ch 10)

BK 7 Activities in pp. 108, 111, 120, 186

BK 8 Activities in pp. 190, 206, 319 (Ch 14), 320 (Ch 17)

Multidisciplinary Approach

BK 6 pp. 14 (Checkpoint/1), 120 (Checkpoint/1), 248 (Project)

BK 7 pp. 13 (Example 12), 18 (Example 21), 19 (HOTS), 111 (Biography), 261 (C2 and C4)

BK 8 pp. 87 (Ex 14), 119 (Hardy-Ramanujan number), 146 (GST), 218 (Examples 20 & 21), 287 (Project)

Multidisciplinary Approach involves several different subjects of study.

"**Experiential Learning** is learning imbibed through observing, understanding, practising and experiencing."

– 21st Century Skills Handbook by CBSE

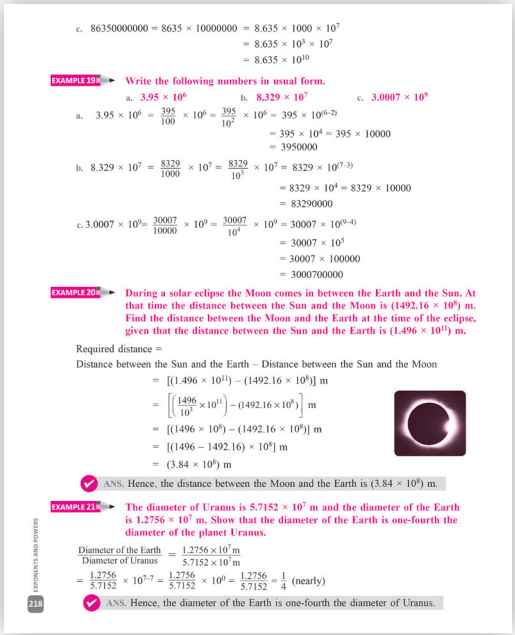

c. 86350000000 = 8635 × 10000000 = 8.635 × 1000 × 10^7
= 8.635 × 10^3 × 10^7
= 8.635 × 10^{10}

EXAMPLE 19 Write the following numbers in usual form.
a. 3.95 × 10^6 b. 8.329 × 10^7 c. 3.0007 × 10^9

a. 3.95 × 10^6 = $\frac{395}{100}$ × 10^6 = $\frac{395}{10^2}$ × 10^6 = 395 × $10^{(6-2)}$
= 395 × 10^4 = 395 × 10000
= 3950000

b. 8.329 × 10^7 = $\frac{8329}{1000}$ × 10^7 = $\frac{8329}{10^3}$ × 10^7 = 8329 × $10^{(7-3)}$
= 8329 × 10^4 = 8329 × 10000
= 83290000

c. 3.0007 × 10^9 = $\frac{30007}{10000}$ × 10^9 = $\frac{30007}{10^4}$ × 10^9 = 30007 × $10^{(9-4)}$
= 30007 × 10^5
= 30007 × 100000
= 3000700000

EXAMPLE 20 During a solar eclipse the Moon comes in between the Earth and the Sun. At that time the distance between the Sun and the Moon is (1492.16 × 10^8) m. Find the distance between the Moon and the Earth at the time of the eclipse, given that the distance between the Sun and the Earth is (1.496 × 10^{11}) m.

Required distance =
Distance between the Sun and the Earth – Distance between the Sun and the Moon
= [(1.496 × 10^{11}) – (1492.16 × 10^8)] m
= $\left[\left(\frac{1496}{10^3} \times 10^{11}\right) - (1492.16 \times 10^8)\right]$ m
= [(1496 × 10^8) – (1492.16 × 10^8)] m
= [(1496 – 1492.16) × 10^8] m
= (3.84 × 10^8) m

ANS. Hence, the distance between the Moon and the Earth is (3.84 × 10^8) m.

EXAMPLE 21 The diameter of Uranus is 5.7152 × 10^7 m and the diameter of the Earth is 1.2756 × 10^7 m. Show that the diameter of the Earth is one-fourth the diameter of the planet Uranus.

$\frac{\text{Diameter of the Earth}}{\text{Diameter of Uranus}} = \frac{1.2756 \times 10^7 \text{ m}}{5.7152 \times 10^7 \text{ m}}$
$= \frac{1.2756}{5.7152} \times 10^{7-7} = \frac{1.2756}{5.7152} \times 10^0 = \frac{1.2756}{5.7152} = \frac{1}{4}$ (nearly)

ANS. Hence, the diameter of the Earth is one-fourth the diameter of Uranus.

EXPONENTS AND POWERS 218

BK 8, p. 218 (Examples 20 and 21) includes: Physics

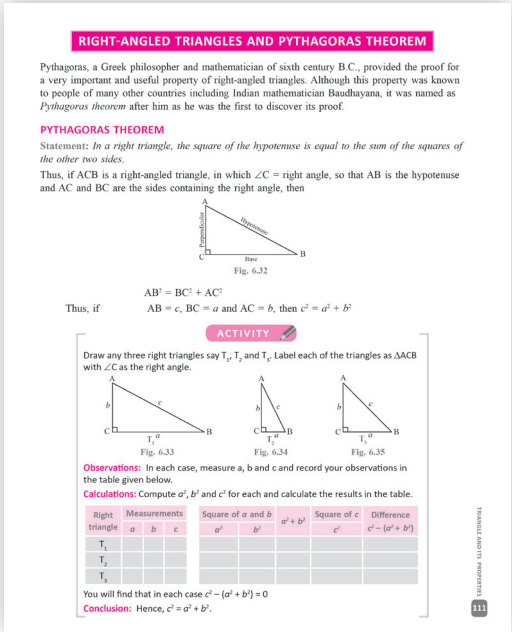

RIGHT-ANGLED TRIANGLES AND PYTHAGORAS THEOREM

Pythagoras, a Greek philosopher and mathematician of sixth century B.C., provided the proof for a very important and useful property of right-angled triangles. Although this property was known to people of many other countries including Indian mathematician Baudhayana, it was named as *Pythagoras theorem* after him as he was the first to discover its proof.

PYTHAGORAS THEOREM

Statement: *In a right triangle, the square of the hypotenuse is equal to the sum of the squares of the other two sides.*

Thus, if ACB is a right-angled triangle, in which ∠C = right angle, so that AB is the hypotenuse and AC and BC are the sides containing the right angle, then

Fig. 6.32

$AB^2 = BC^2 + AC^2$

Thus, if AB = c, BC = a and AC = b, then $c^2 = a^2 + b^2$

ACTIVITY

Draw any three right triangles say T_1, T_2 and T_3. Label each of the triangles as ΔACB with ∠C as the right angle.

Fig. 6.33 Fig. 6.34 Fig. 6.35

Observations: In each case, measure a, b and c and record your observations in the table given below.

Calculations: Compute a^2, b^2 and c^2 for each and calculate the results in the table.

Right triangle	Measurements			Square of a and b		$a^2 + b^2$	Square of c	Difference
	a	b	c	a^2	b^2		c^2	$c^2 - (a^2 + b^2)$
T_1								
T_2								
T_3								

You will find that in each case $c^2 - (a^2 + b^2) = 0$

Conclusion: Hence, $c^2 = a^2 + b^2$.

TRIANGLE AND ITS PROPERTIES 111

BK 7, p. 111

Listed here are just a few illustrative examples of NEP-compliant pages. We will be happy to provide the other page references.

NEP NIPUN CBA SAFAL

NEP NIPUN CBA SAFAL NEP NIPUN CBA SAFAL NEP NIPUN CBA SAFAL NEP NIPUN CBA SAFAL NEP NIPUN CBA SAFAL NEP NIPUN CBA SAFAL NEP NIPUN CBA SAFAL NEP NIPUN CBA SAFAL NEP NIPUN CBA SAFAL NEP NIPUN CBA SAFAL NEP NIPUN CBA SAFAL NEP NIPUN CBA SAFAL NEP NIPUN CBA SAFAL NEP NIPUN CBA SAFAL NEP NIPUN CBA SAFAL NEP NIPUN CBA SAFAL NEP NIPUN CBA SAFAL NEP NIPUN CBA SAFAL NEP NIPUN CBA SAFAL NEP

Ratna Sagar support for NEP, CBA, SAFAL, etc. — Available on request

- Model question papers for CBA
- Summaries & paraphrase
- Extra activities & projects
- Extra questions
- Sample questions (SAFAL for classes 3, 5 & 8)
- Workshops
- More as newer policies are announced

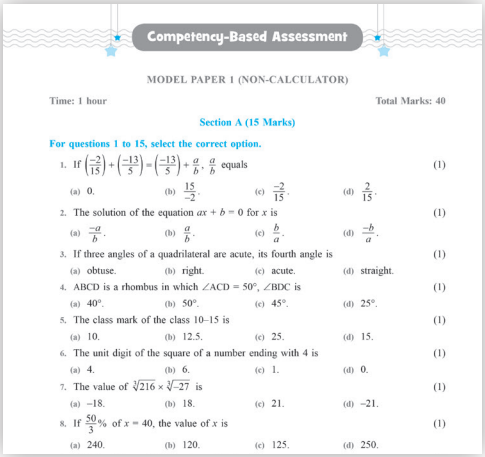

Competency-Based Assessment

MODEL PAPER 1 (NON-CALCULATOR)

Time: 1 hour — Total Marks: 40

Section A (15 Marks)

For questions 1 to 15, select the correct option.

1. If $\left(\frac{-2}{15}\right)+\left(\frac{-13}{5}\right)=\left(\frac{-13}{5}\right)+\frac{a}{b}$, $\frac{a}{b}$ equals (1)
   (a) 0. (b) $\frac{15}{-2}$. (c) $\frac{-2}{15}$. (d) $\frac{2}{15}$.
2. The solution of the equation $ax + b = 0$ for x is (1)
   (a) $\frac{-a}{b}$. (b) $\frac{a}{b}$. (c) $\frac{b}{a}$. (d) $\frac{-b}{a}$.
3. If three angles of a quadrilateral are acute, its fourth angle is (1)
   (a) obtuse. (b) right. (c) acute. (d) straight.
4. ABCD is a rhombus in which $\angle ACD = 50°$, $\angle BDC$ is (1)
   (a) 40°. (b) 50°. (c) 45°. (d) 25°.
5. The class mark of the class 10–15 is (1)
   (a) 10. (b) 12.5. (c) 25. (d) 15.
6. The unit digit of the square of a number ending with 4 is (1)
   (a) 4. (b) 6. (c) 1. (d) 0.
7. The value of $\sqrt[3]{216} \times \sqrt[3]{-27}$ is (1)
   (a) −18. (b) 18. (c) 21. (d) −21.
8. If $\frac{50}{3}$% of $x = 40$, the value of x is (1)
   (a) 240. (b) 120. (c) 125. (d) 250.

CBA Test paper, Mathematics 8

Our forever support

Teacher's Companions

Resource material to support teachers

Comprehensive lesson plans, worksheets and more

eLive 2.0

Innovative and comprehensive digital content such as 2-D and 3-D animation, test generator, eBooks, concept maps, videos, infographics, slideshows and more

Apps

Apptive Learn

eLive 2.0 APPTIVE LEARN

Apptive Practice

eLive 2.0 APPTIVE PRACTICE

Teacher-training Workshops

We train 60,000+ teachers across 5,000+ schools

Theme-based Notebooks, Planners and Posters

Forty years ago, Ratna Sagar made a commitment to education with this pledge:

> "Ratna Sagar stems from a deeply-felt desire to present only the finest in books . . . (our books) will represent exemplary standards of book publication and will embody the highest levels of teaching methodology, design and presentation, and pedagogical effectiveness."

We are proud to have lived up to our pledge.
And we promise to continue doing so.

Education, Our Mission!